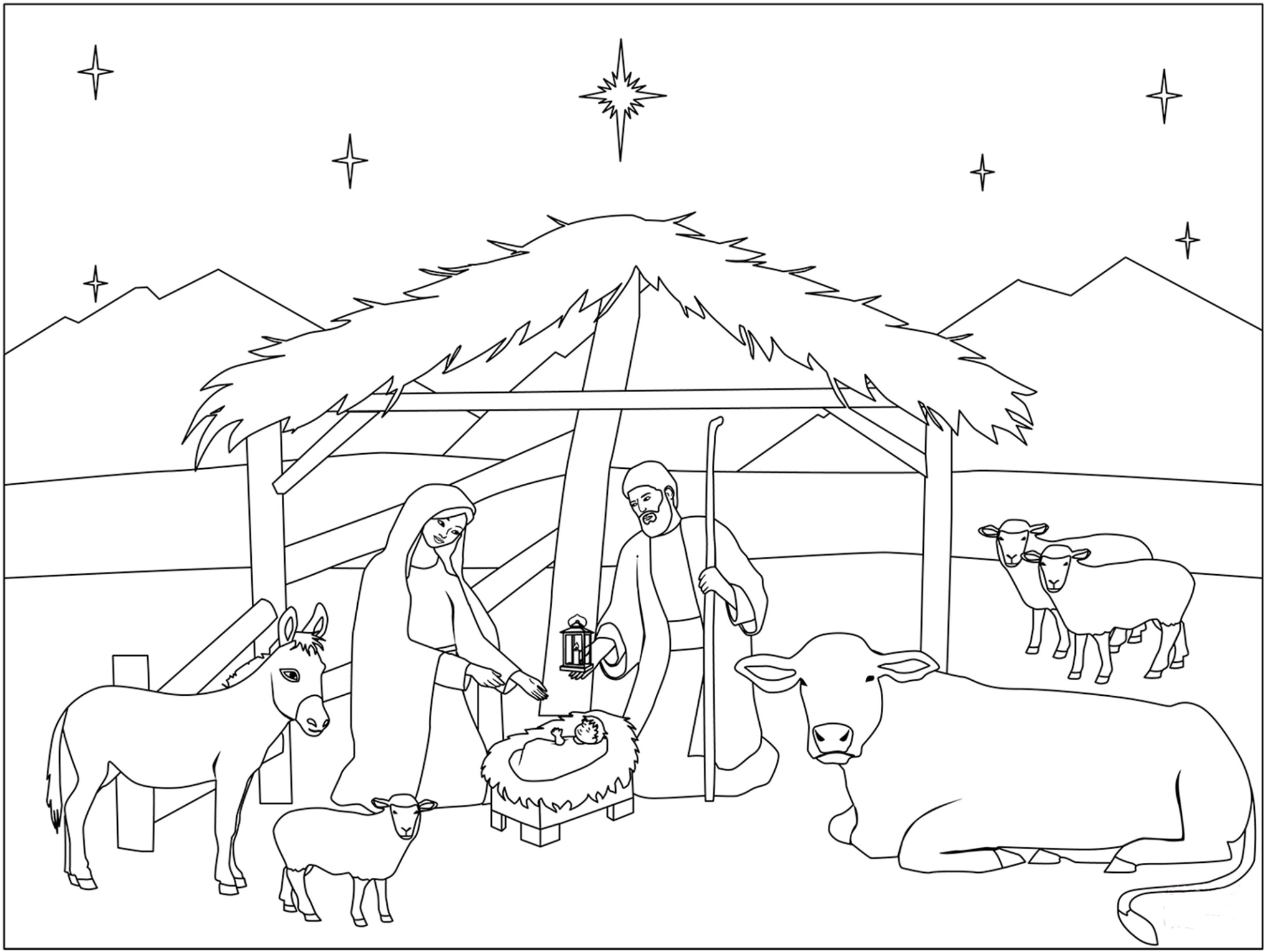

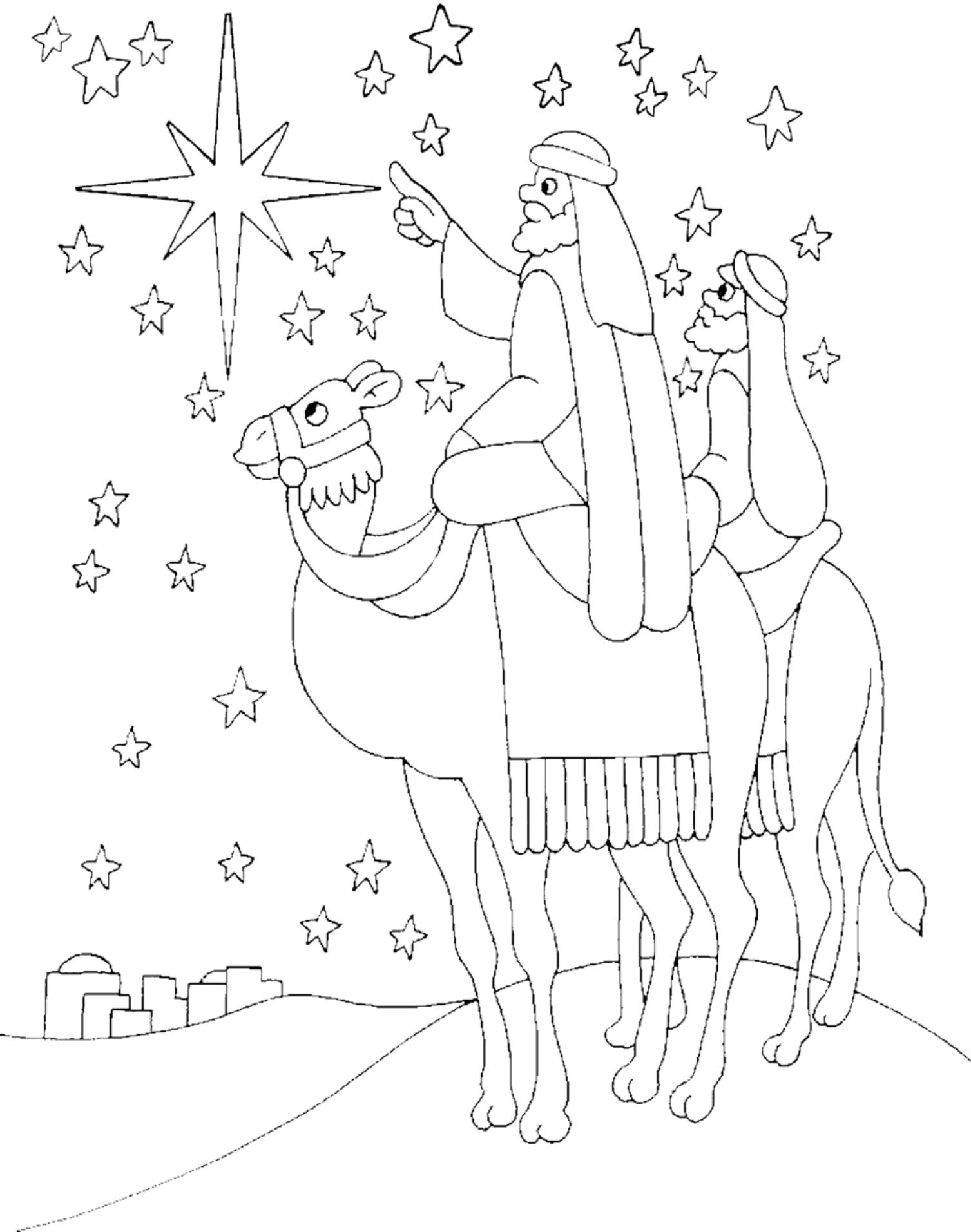

Help die herders om hul skape te vind

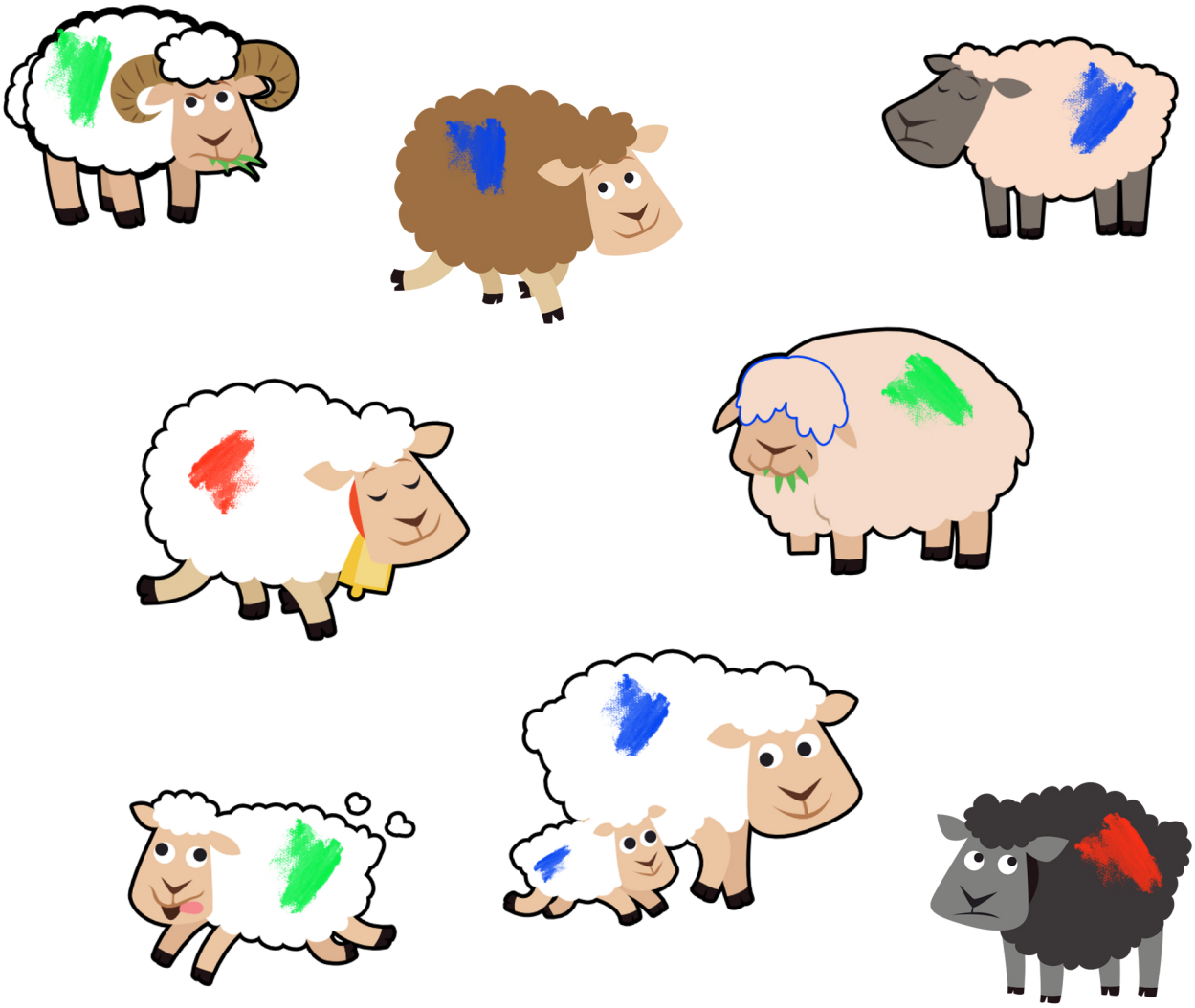

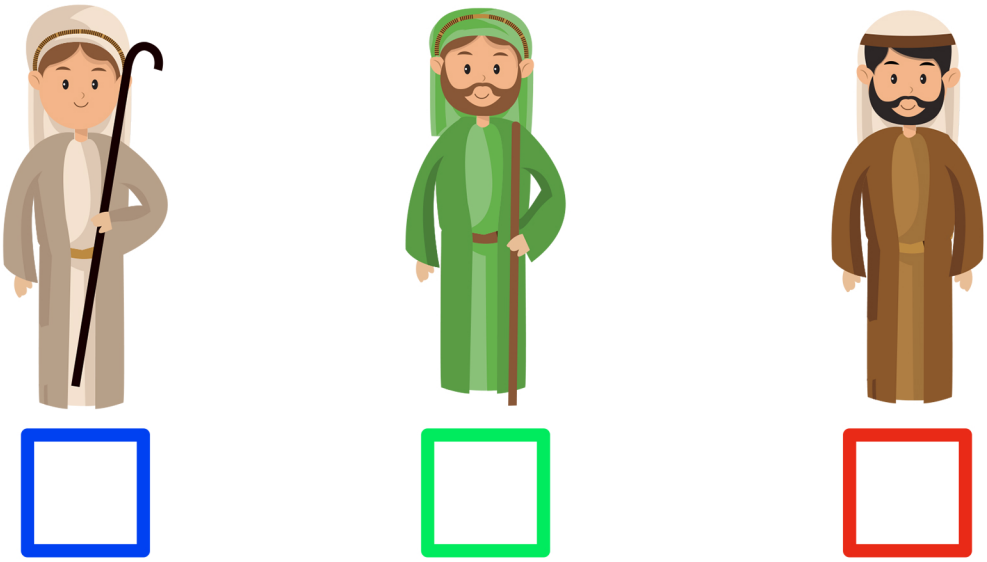

Hoeveel skape behoort aan elke herder?

Soek die 6 verskille

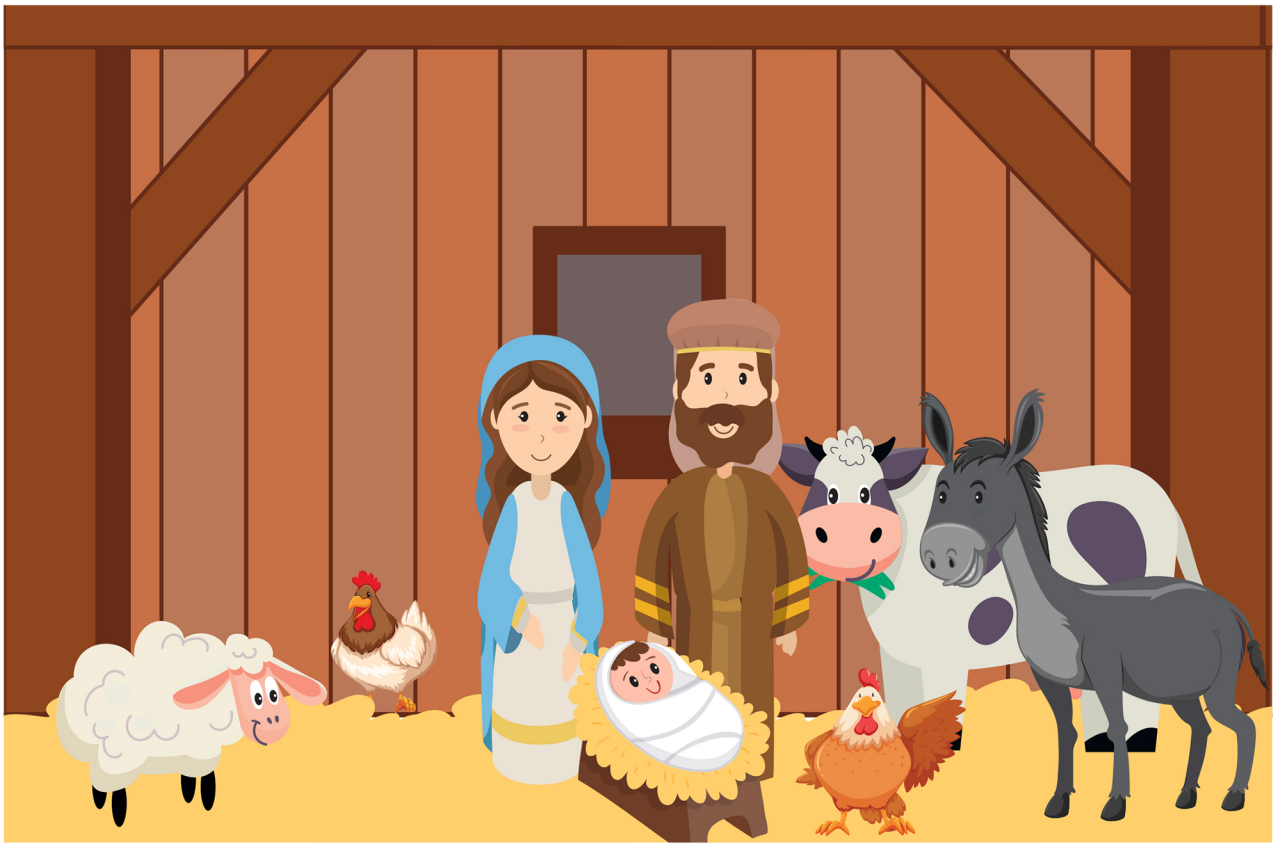

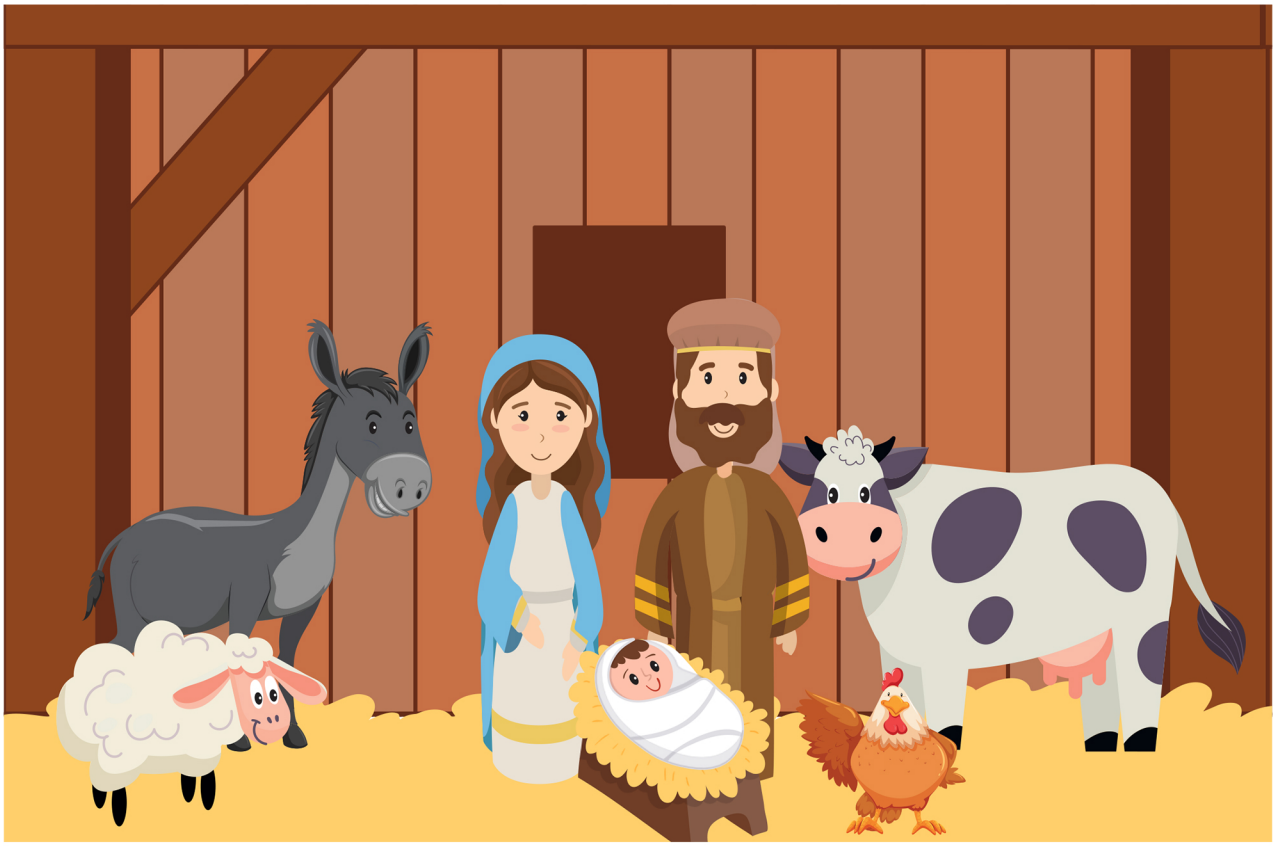